P3's Home Learning

Tuesday 16th February 2021

Note:

Microsoft Team catch up at 11am. So good to have so many on! I am super proud of you!

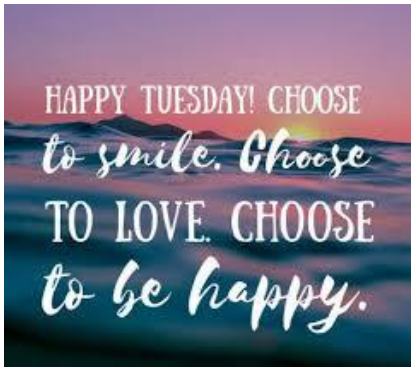

Remember to upload your work to SeeSaw or email to Mrs Scott at gw14scottlynne@glow.ea.glasgow.sch.uk. I am online from 9am -3pm to help.

Literacy:

Grammar: Rhyme

(Watch/listen to my direct teaching point on SeeSaw and then complete this follow up work or join MS Teams for this lesson)

Words that rhyme end with the same sound. For example,

Bee – Knee

High – Fly note that igh and y do not have the same spelling but they sound the same.

Cook – Book

Identify the Rhyming Words

Read the following poems. Can you identify the words that rhyme at the end of the line?

Heel-Toe	Shampoo
Why not try to walk heel-toe? It's quite the safest way to go.	Don't get shampoo in our eye, I'm sure I don't need to say why.

You never know; if you're a chancer It might make you a better dancer	That stuff really stings If you haven't got wings And you can't find a safe place to fly.

Rhyming Tree

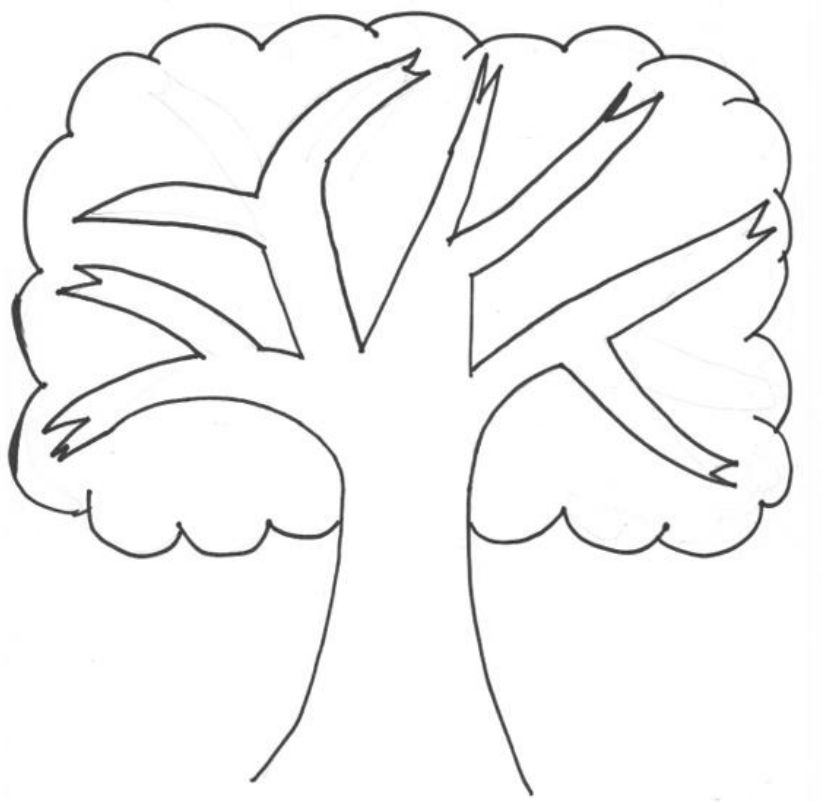

Choose a root word from the table below and write it at the bottom of the tree trunk.

bug	end	far	sky
right	street	chair	boat

How many rhyming words can you add to the branches? If you need more branches, add them.

Can you write a small rhyming poem using these rhyming words?

Numeracy: Time: Revision

(Watch/listen to my direct teaching point on SeeSaw and then complete this follow up work or join MS Teams for this lesson)

1. a Write down the days of the week **in order**.

   b Write down the months of the year **in order**.

2. Write the time shown on each clock :-

a 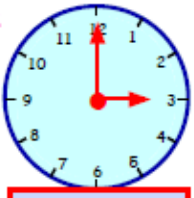

b 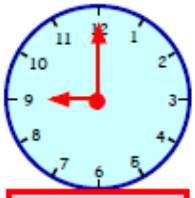

c 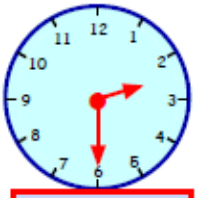

d 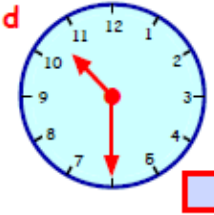

e 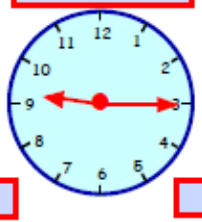

f 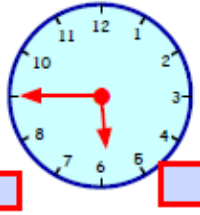

3. a What is the month just **after** September ?

   b What is the month just **before** January ?

   c What is the **7th** month ?

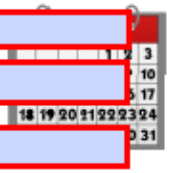

4.

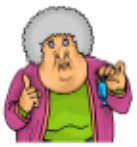

a Today is Tuesday. I will visit my gran in **3 days** time.

   On what day will I visit my gran ?

   b Today is Saturday. My dad's birthday was **2 days ago**.

   On what day was his birthday ?

5.

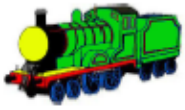

My train leaves at 9 o'clock. The journey takes **4 hours**.

   At what time will I arrive at my destination ?

6. How many minutes are there in 1 hour? _____

7. How many minutes are there in half an hour? _____
8. How many minutes are there in quarter of an hour? _____
9. How many minutes are there three quarters of an hour? _____

10. Match the digital clock and analogue clock that shows the same time.

1) 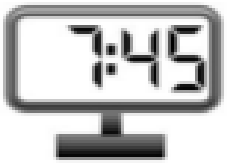

2) 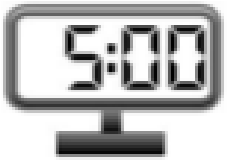

3) 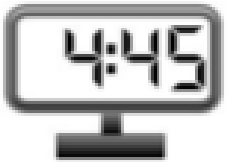

4) 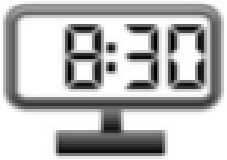

5) 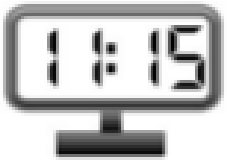

a) 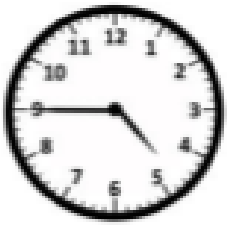

b) 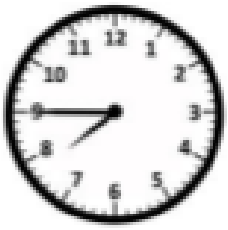

c) 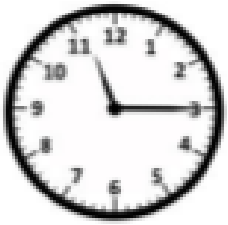

d) 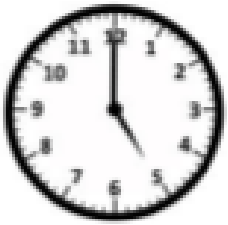

e) 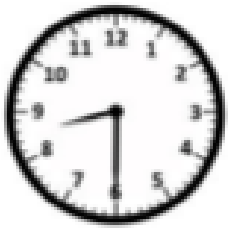

11. Write down the time on each clock in 2 ways:

(use 'in the morning', 'in the afternoon', 'at night' and am or pm)

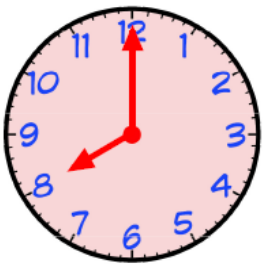 in the morning	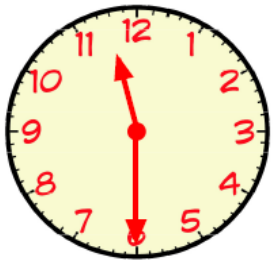 just before lunch	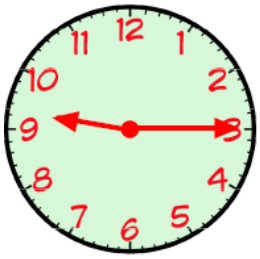 bedtime
3:00 school stops	6:15 wake up early	7:45 putting your PJs on

Choose Hot or Mild questions- or both- below.

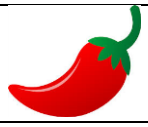

1.

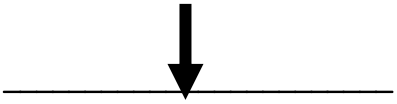

What number is the arrow pointing to?

2. Round 7287 to the nearest 10.
3. Write 4203 in words.
4. What is the missing number?
   144, 148, ?, 156
5. 3 3 9
   + 1 1 6

   ---
6. 3 8 2
   - 2 1 5

7.

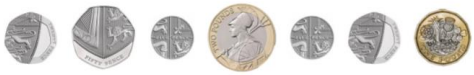

How much altogether?

8.

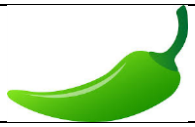

I buy a toy at £5.85 and a book at £3.75. How much do I pay altogether?

1. What number is the arrow pointing to?

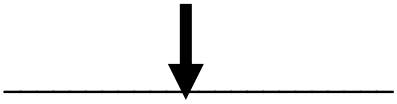

2. Round 76 to the nearest 10.
3. Write two hundred and sixty-six in digits.
4. What is the missing number?
   90, 95, ? , 105
5. 7 9
   + 1 3

   ---
6. 7 3
   - 2 5

7.

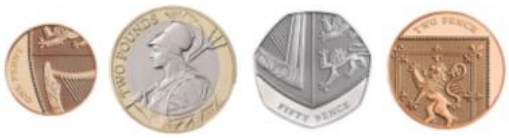

How much altogether?

8. I buy a comic at £1.45 and a packet of crisps at £0.96. How much do I pay altogether?

9. Convert 420p to £'s 10. > < or = 32 – 3 □ 24 + 5	9. Convert 50p to £'s 10. > < or = 15 – 3 □ 6 + 6

Topic: Scotland

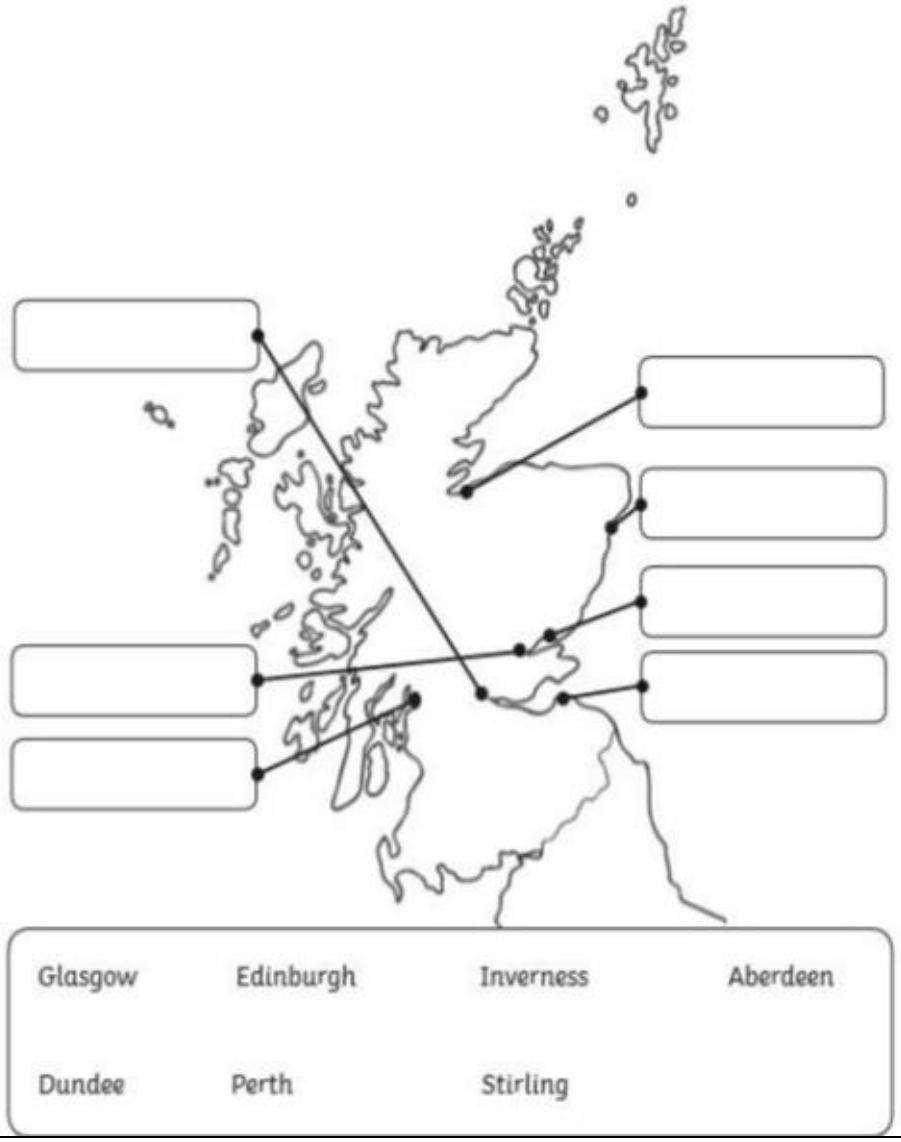

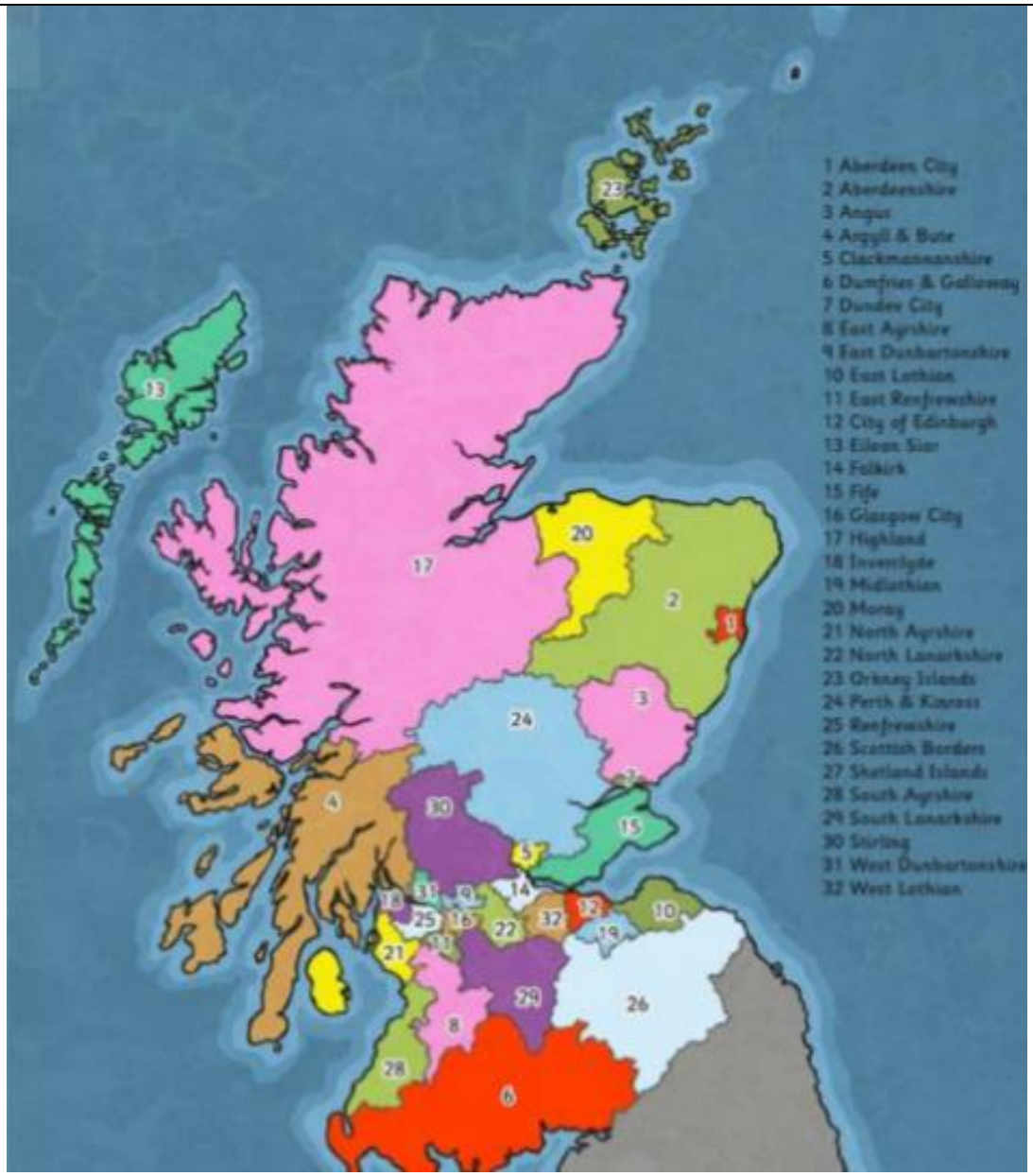

Use the map on the next page, or the internet, to find out where the cities are in Scotland.

Health & Wellbeing:-

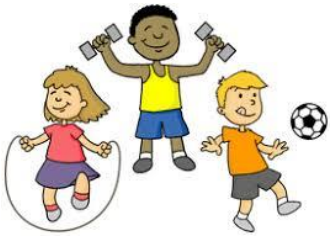

Workout: Join Mrs Scott after our 11am class team chat for some fun fitness. Have your trainers on and some water ready!

Send your exercise requests to Mrs Scott on our team chat and send any of your favourite tunes for our P3 Workout playlist.

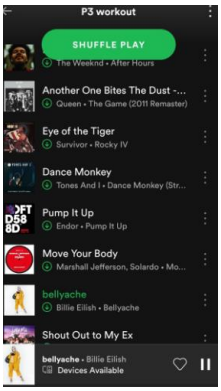