P3's Home Learning

Tuesday 2nd February 2021

Note:

Microsoft Team catch up at 11am. So good to have so many on! I am super proud of you!

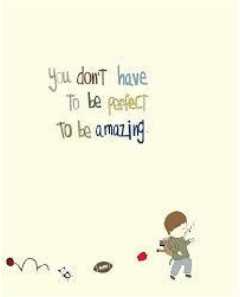

Remember to upload your work to SeeSaw or email to Mrs Scott at gw14scottlynne@glow.ea.glasgow.sch.uk. I am online from 9am -3pm to help.

Literacy:

Grammar: Rhyme

(Watch/listen to my direct teaching point on SeeSaw and then complete this follow up work or join MS Teams for this lesson)

Words that rhyme end with the same sound. For example,

Bee – Knee

High – Fly note that igh and y do not have the same spelling but they sound the same.

Cook – Book

https://www.bbc.co.uk/bitesize/topics/zjhhvcw/articles/zq jgrdm

Can you think of anywhere you have heard rhyming words before?

1.

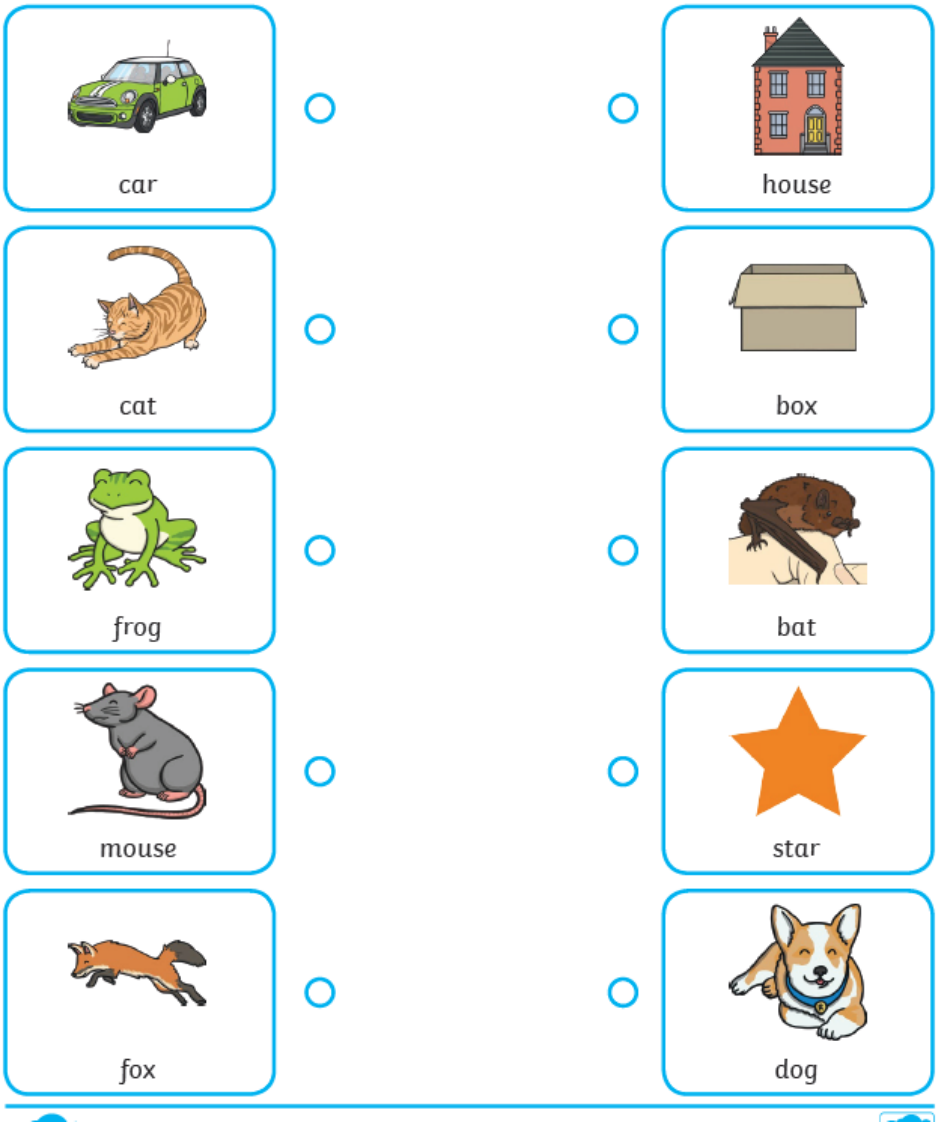

Draw a line to connect the words that rhyme.

2. For each of the words below, find 3 rhyming words:-

cat 1_____ 2_____ 3_____

dog 1_____ 2_____ 3_____

pen 1_____ 2_____ 3_____

man 1_____ 2_____ 3_____

bed 1_____ 2_____ 3_____

bun 1_____ 2_____ 3_____

bell 1_____ 2_____ 3_____

hair 1_____ 2_____ 3_____

ring 1_____ 2_____ 3_____

snake 1_____ 2_____ 3_____

meat 1_____ 2_____ 3_____

3.

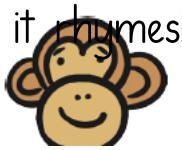

Can you complete the following poem so that it rhymes?

Monkey Poem

Monkey is funny, he swings from a tree,
His tail helps him balance, he's gentle as can ___
With a long curly tail and fur on his back,
He eats bananas and nuts for a nice healthy _____

be	see	knee
black	snack	pack

Numeracy: Time: Quarter Past & Quarter To

(Watch/listen to my direct teaching point on SeeSaw and then complete this follow up work or join MS Teams for this lesson)

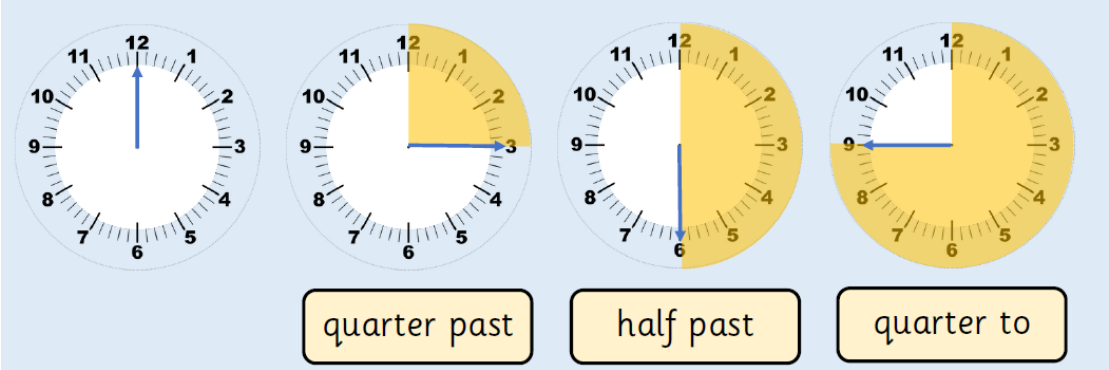

Look at the clocks. How has the minute hand (long hand) travelled?

It has moved a quarter turn each time.

When the BIG hand is at 3 the time reads, quarter past the hour.

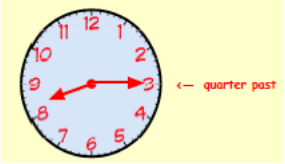

This clock reads **quarter past 8**.

Notice the hour hand (short hand) is just quarter of the way from 8 to 9.

When the BIG hand is at 9 the time reads, quarter past the hour.

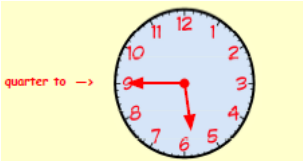

This clock reads **quarter to 6**.

Notice the hour hand (short hand) is three quarters of the way from 5 to 6. This is always the trickiest part of telling time. So just remember, when the minute hand points to 9, we say quarter to the hour that is coming up, not the hour that is currently.
Let's practise.

1. How many minutes are there in 1 hour? _____
2. How many minutes are there in half an hour? _____
3. How many minutes are there in quarter of an hour? _____

4. How many minutes are there three quarters of an hour? _____

5.

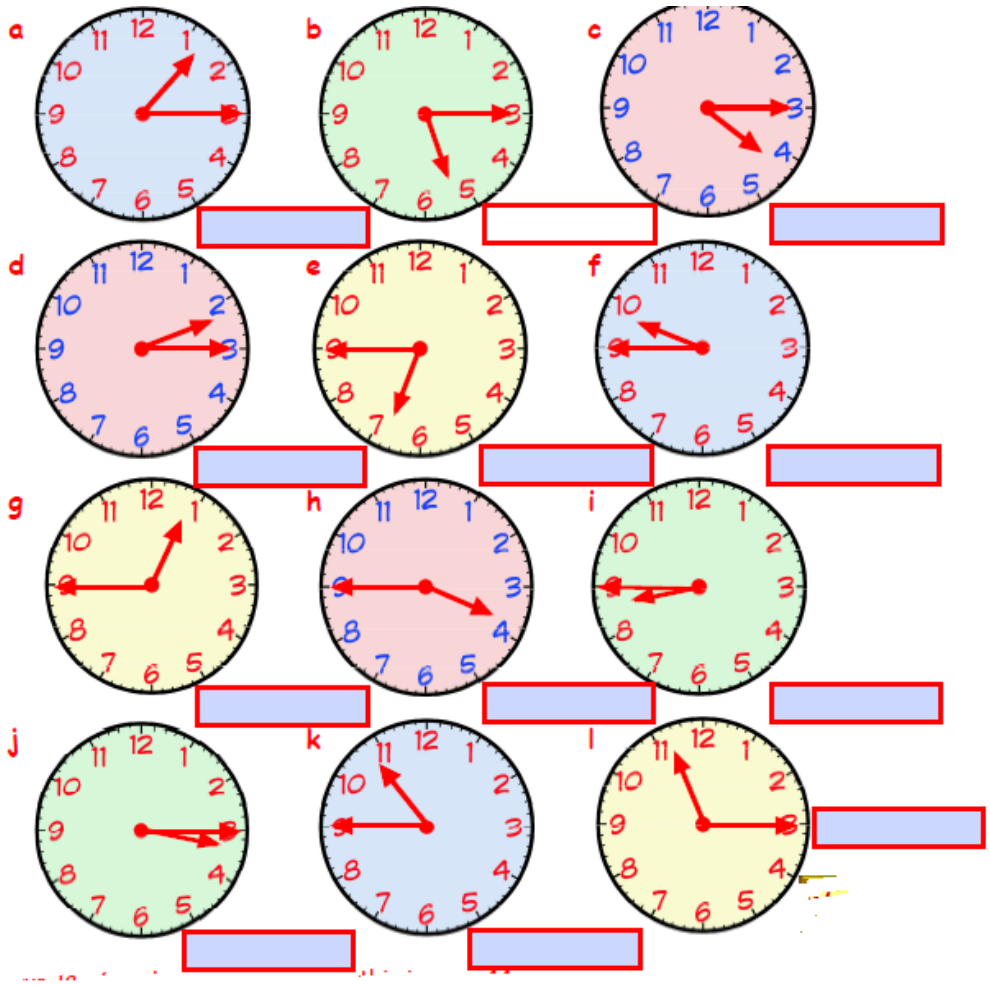

Write the time for each clock.

6.

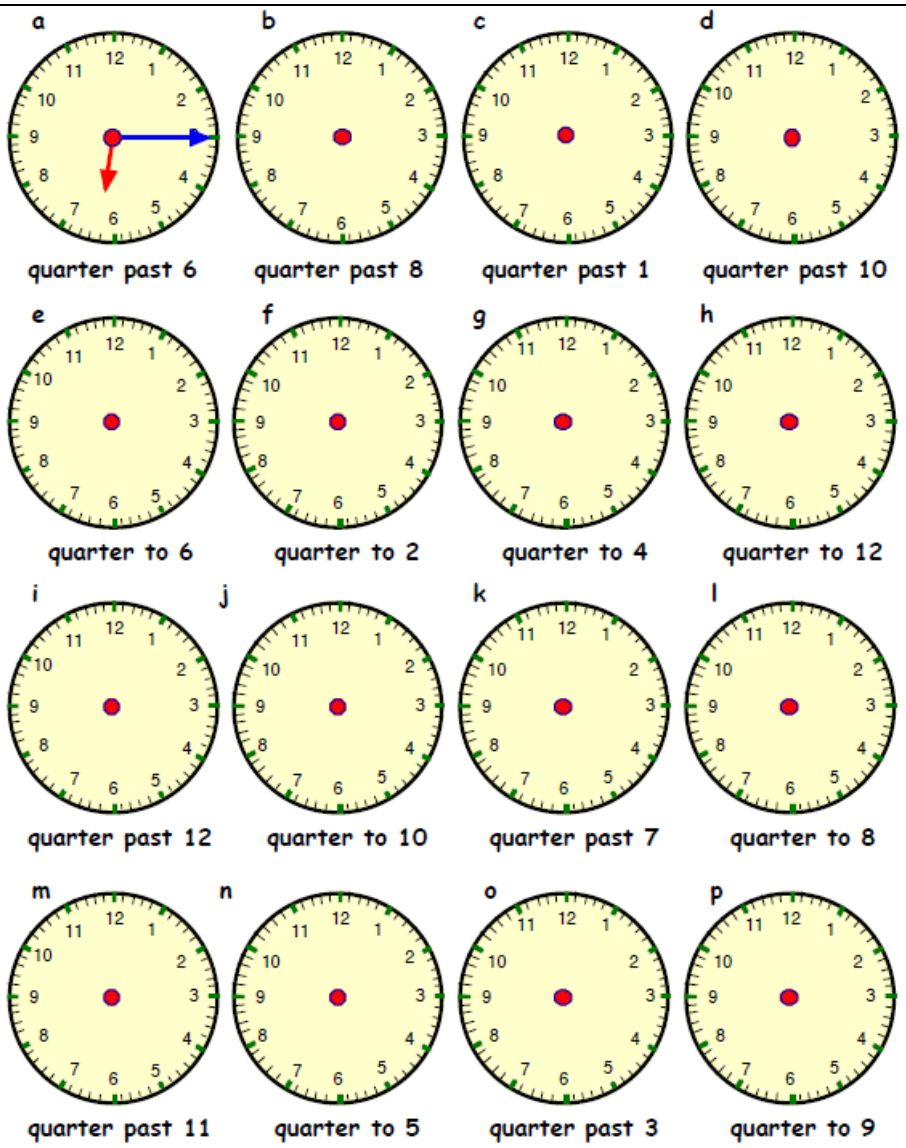

Draw the hands on each clock to show the correct time. The first one has been done for you. Remember to use a ruler.

7.

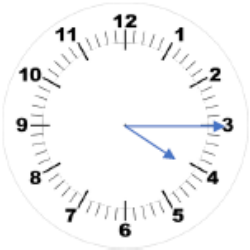

Circle the correct time.

quarter past 3 quarter past 4

quarter past 5 quarter past 2

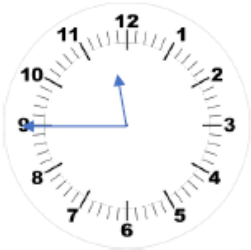

quarter to 12 quarter to 9

quarter to 8 quarter to 7

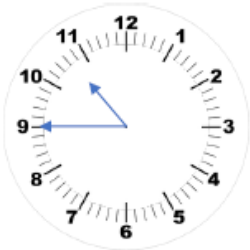

quarter to 9 quarter to 10

quarter to 8 quarter to 11

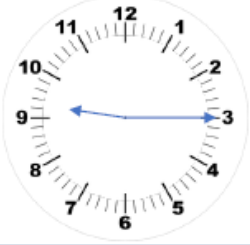

quarter past 4 quarter past 9

quarter past 3 quarter past 10

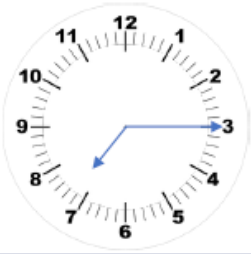

quarter past 4 quarter past 3

quarter past 8 quarter past 7

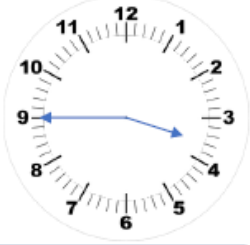

quarter to 3 quarter to 9

quarter to 4 quarter to 10

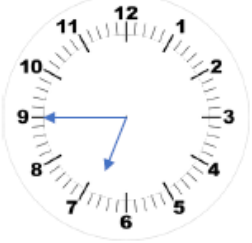

quarter to 7 quarter past 7

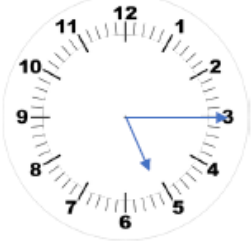

quarter to 5 quarter past 5

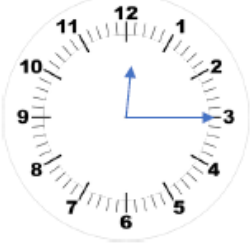

quarter to 12 quarter past 3

quarter to 3 quarter past 12

masterthecurriculum.co.uk

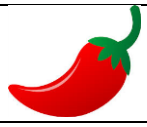

Choose Hot or Mild questions- or both- below.

1. Round 3051 to the nearest 10.
2. What is the missing number ?
   185, 190, 195, ?, 205
3. 4 2 7
   + 3 5 7

   ---
4. 9 0 0 (top tip -1 from each number to avoid exchanging)
   - 2 0 8

5.

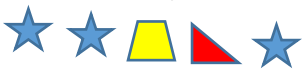

What is the next shape in the sequence?

6. What is the least amount of notes/coins I can have for £9.99?
7.

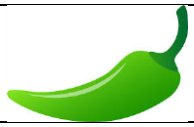

Round 1394 to the nearest 100.

1. Write three hundred and three in digits.
2. 4 6
   + 3 7

   ---
3. 6 0
   - 2 5

4.

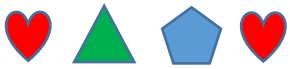

What is the next shape in the sequence?

5. What is the least amount of notes/coins that I can have for £6.72?
6. Round 189 to the nearest 100.
7.

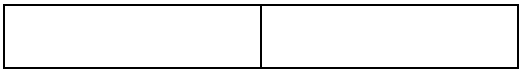

Shade in $\frac{1}{2}$ of the shape below

8. 4 + 21 + 3 = ?

8. Shade in $\frac{1}{4}$ of the shape below

9. How days are there altogether in May, Sep and December?

10. How many minutes are there in 2 hours?

9. What day is 3 days after Sunday?

10. How many hours are there in a day?

Topic: Scotland

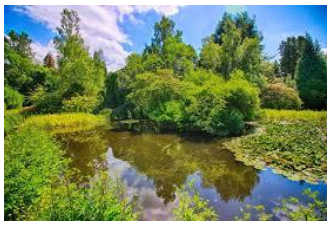

Lately we have been finding out about our local area and what areas surround it.

This week, let's explore 'natural areas' (e.g green spaces, parks etc) near you. You will have no doubt walked your socks off and explored everywhere local in lockdown :O).

Pick one of these areas for example Rosshall Park. Try and visit it again. Look closely. Is this environment being cared for by our community well e.g. no litter, play park all in full working order, no vandalism?

Take some pictures to show the rest of the class on

Thursday so we can discuss our next steps on how we can care for our environment.

Health & Wellbeing:-

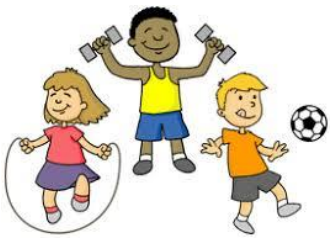

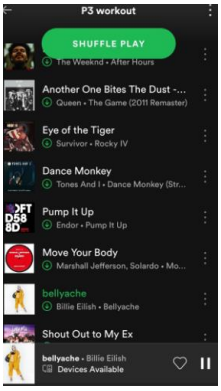

Workout: Join Mrs Scott after our 11am class team chat for some fun fitness. Have your trainers on and some water ready!

Send your exercise requests to Mrs Scott on our team chat and send any of your favourite tunes for our P3 Workout playlist.