Wednesday 20th January 2021

All activities have been uploaded to Seesaw.

Literacy:

Spelling

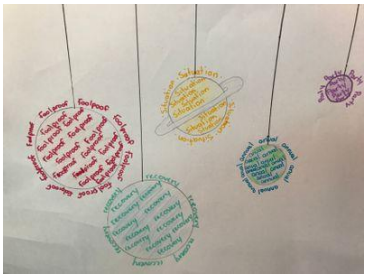

Use your weekly spelling words from Monday. Create a solar system scene. For example

Grammar

Onomatopoeia

Video explaining Onomatopoeia on Seesaw.

After watching this, watch this video with onomatopoeia examples:
https://www.youtubekids.com/watch?v=FBQCgjo1QTU&hl=en-GB

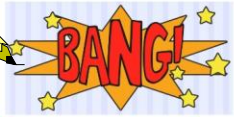

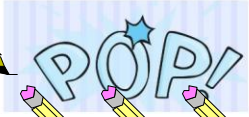

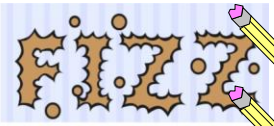

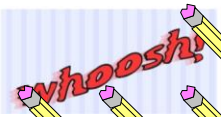

TASK ONE:

Find the missing onomatopoeia sound words for each of these sentences:

thump

crash

shatter

smash

I hit the floor with a _____.

The plate landed with a _____.

The window broke with a great _____.

She heard the children _____.

The waves _____on the shore.

The leaves_____ with a breeze.

The loud animals_____.

groan

bellowed

flutter

I hit the floor with a _____.	She heard the children _____.
The plate landed with a _____.	We heard the cauldron _____.
The window broke with a great _____.	The leaves _____ with a breeze.
The waves _____ on the shore.	The loud animals _____ .

roar
groan
bubble
clatter
smash
clink
swish
flutter

TASK TWO:

Underline the onomatopoeia words in these sentences.

The train spluttered to a halt.

The ribbits of the frog could be heard from the pond.

Birds chirped merrily in the trees.

Rebecca gasped with horror.

We heard the bells jingle on the roof on Christmas Eve.

A breeze wafted by as we sat by the crashing waves.

TASK THREE:

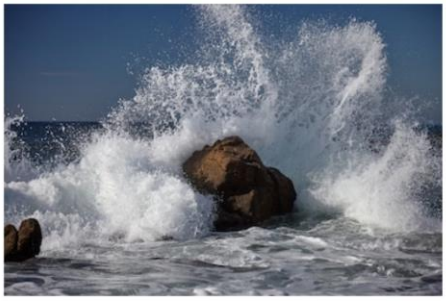

Create a sentence about this picture using onomatopoeia.

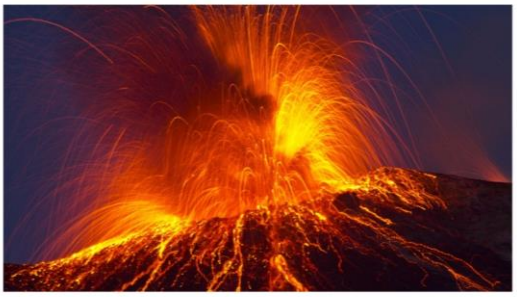

Create a sentence about this picture using onomatopoeia.

Maths/Numeracy:

Data Handling

Bar Graphs

Video explaining Features of a Bar Graph on Seesaw.

After watch this, watch these videos giving examples of bar graphs:

https://www.youtubekids.com/watch?v=6_Tp9QRThmE&hl=en-GB

https://www.youtubekids.com/watch?v=OmLl6pkvV-I&hl=en-GB

Now, look at the bar graphs below and answer the questions that follow.

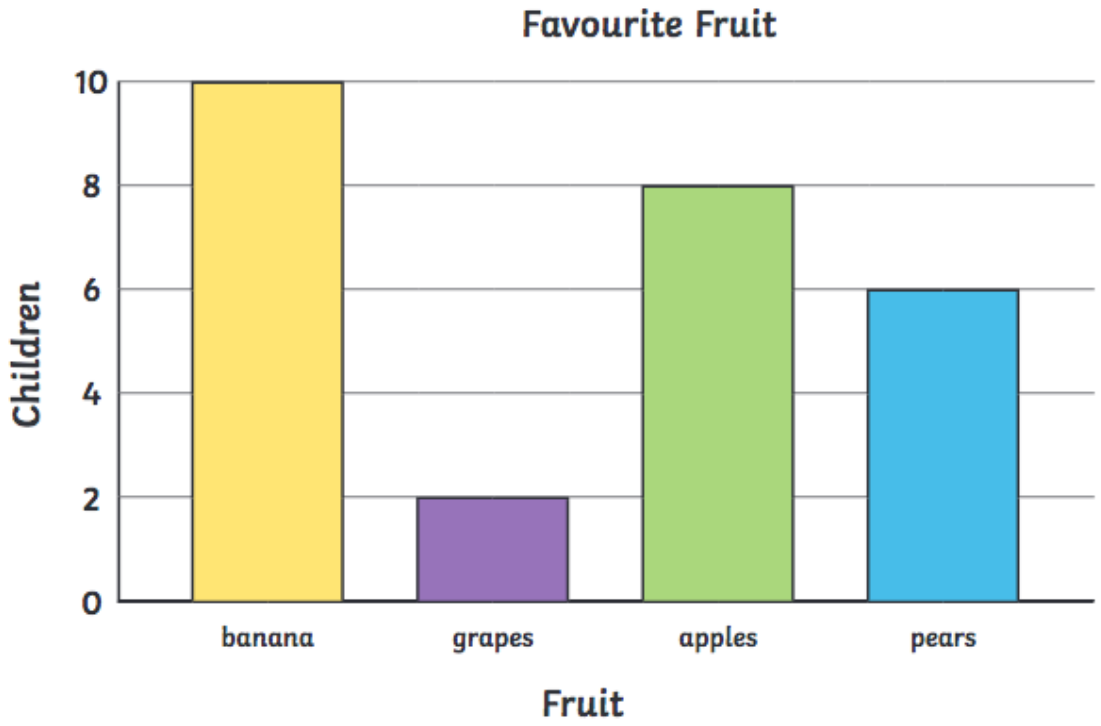

Answer these questions:

1. What is the favourite fruit?
2. How many children chose apples as their favourite fruit?
3. How many more children chose bananas than grapes, as their favourite fruit?
4. How many children chose apples or pears as their favourite fruit?

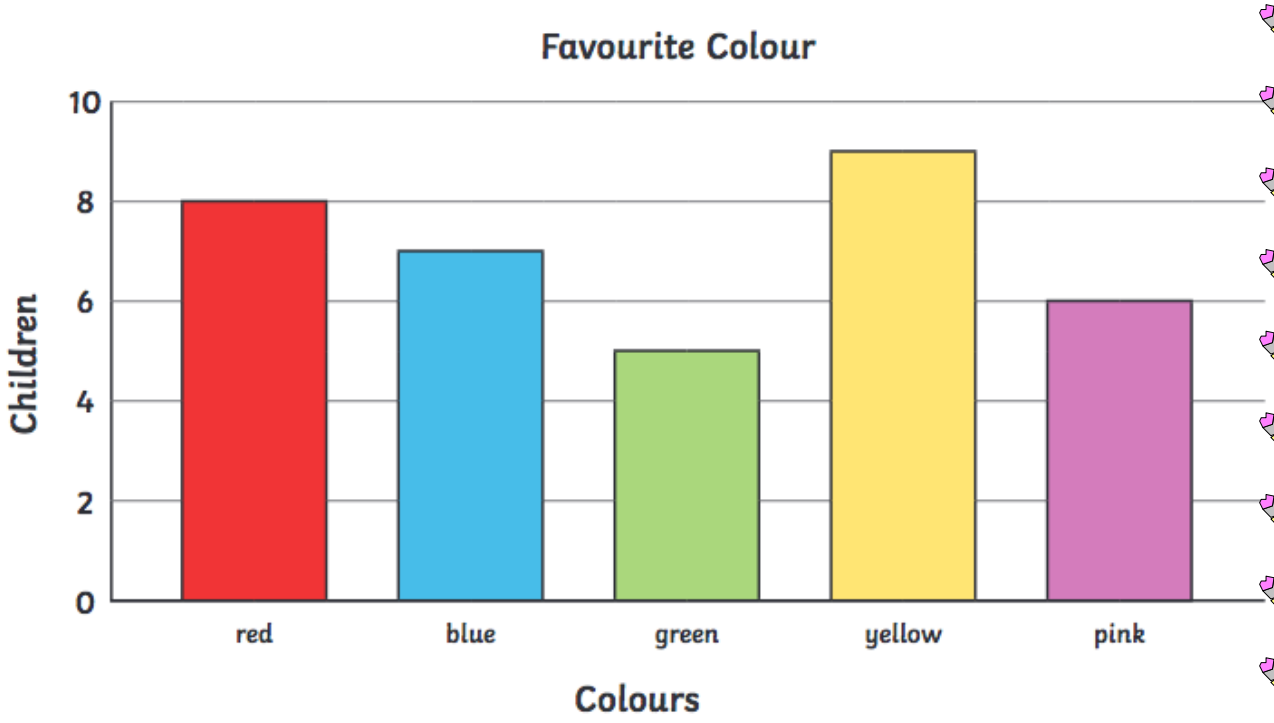

Answer these questions:

1. What is the least favourite colour?
2. How many children chose yellow as their favourite colour?
3. How many fewer children chose green than blue, as their favourite colour?

4. How many children chose pink or red as their favourite colour?

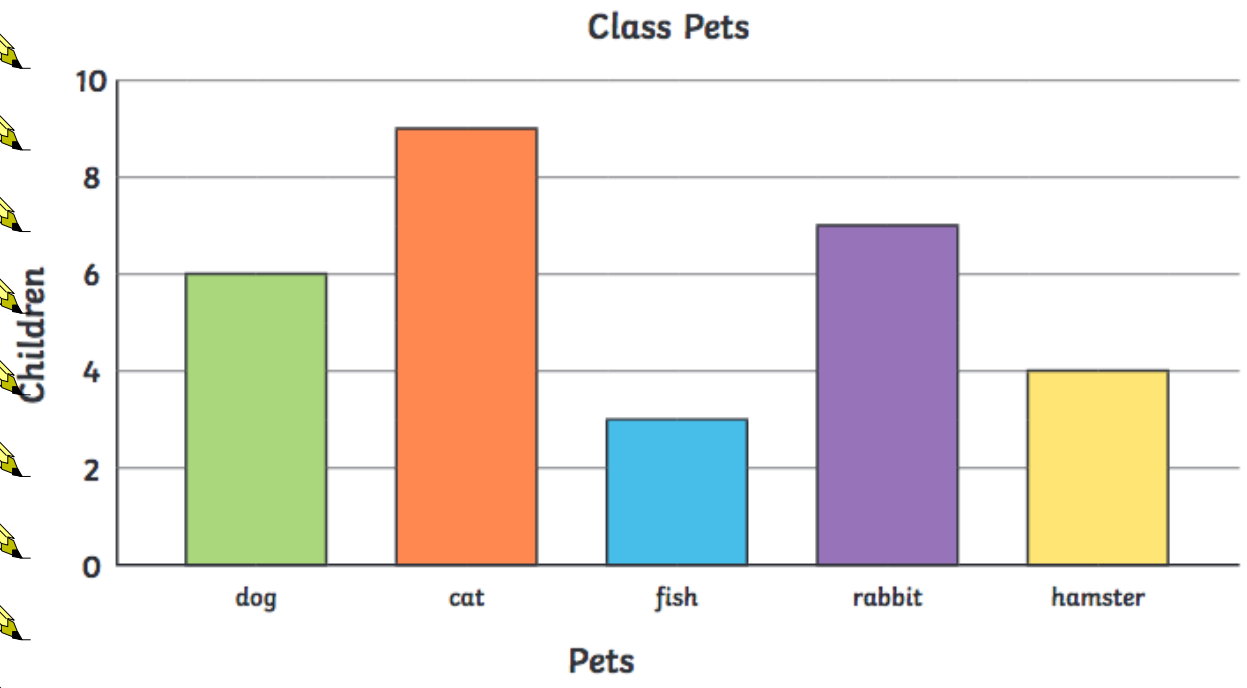

Answer these questions:

1. What is the most common pet?
2. How many pets are there in the class?
3. How many more rabbits than hamster are there?
4. How many fewer dogs than cats are there?

Daily 10

https://www.topmarks.co.uk/maths-games/daily10

Have a go at 10 questions each day.

Choose your own level *(MILD Level 2, HOT Level 3, SPICY Level 4, EXTRA SPICY Level 5-6)*, then choose multiplication and select your challenge.

Good Luck!

Health and Wellbeing:

PE

Joe Wicks

Another of Joe Wicks PE at home sessions. Follow the link below:

https://www.youtube.com/user/thebodycoach1