LI – I am learning to understand hundredths and tenths

Decimals: Hundredths and Tenths

Write the decimal and the fraction of each shaded part.

a.

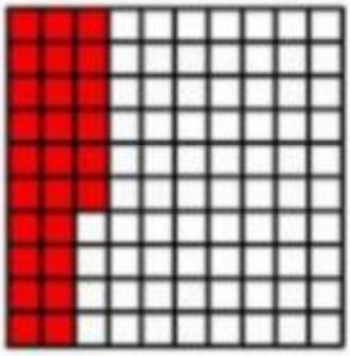

b.

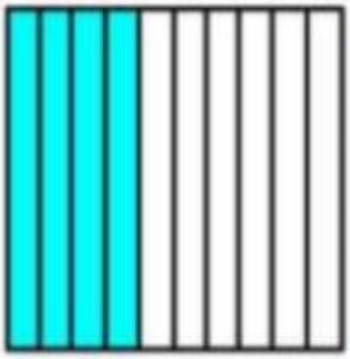

c.

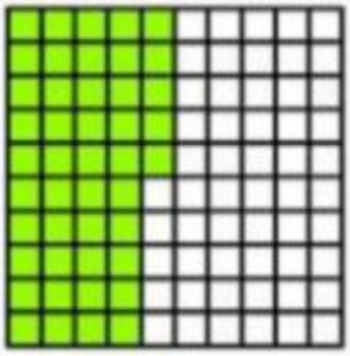

d.

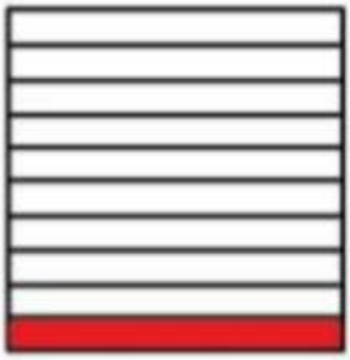

e.

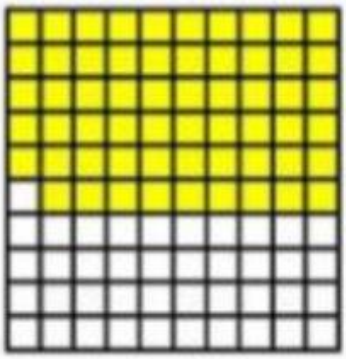

f.

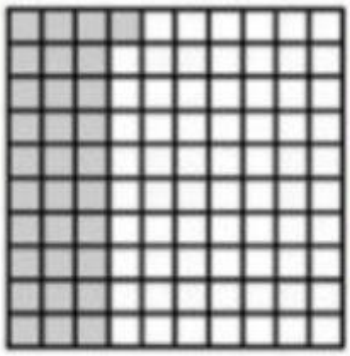

g.

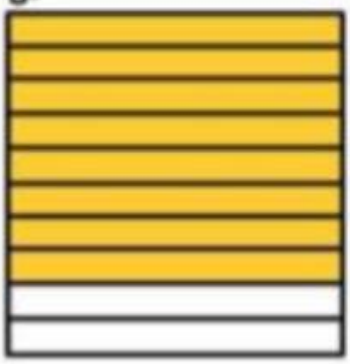

h.

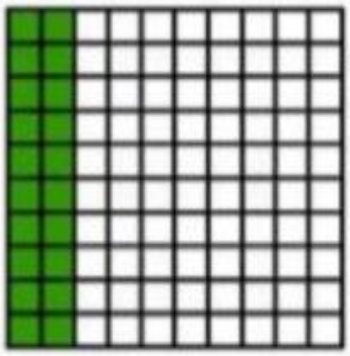