P7 Home Learning- Tuesday 19th January 2021

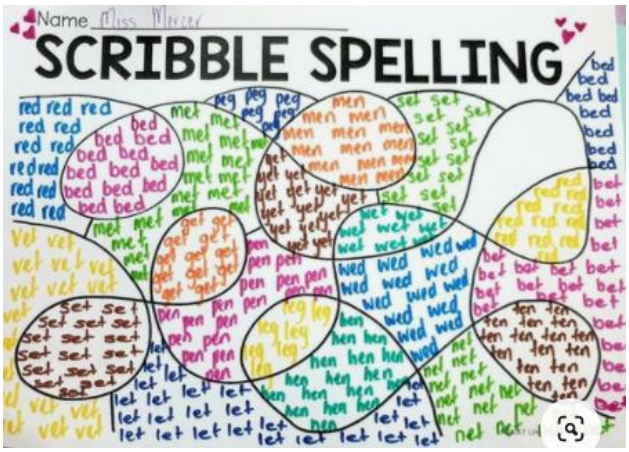

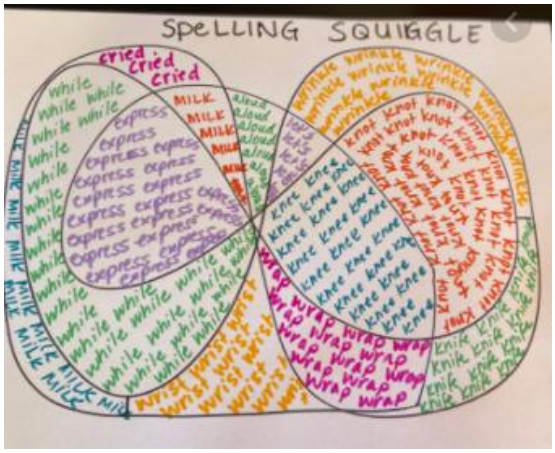

Spelling- Spelling Squiggle/ scribble

- Use this active spelling strategy to practise spelling your weekly spelling words.
- Take your pen/ pencil for a walk to create different sections that are big enough to write each word in multiple times. In each section write one of your spelling words over and over again in a bright colour. Repeat this with your next spelling word, in another section using a different colour and so on. If you have too many sections at the end you can simply colour those sections in and then you will have a lovely spelling squiggle and would have practised spelling each word multiple times.
- Write sentences for 5 of your spelling words.

Question Marks	Exclamation Marks	Full Stops
L.I. To spell un/ en/in/ im words	**L.I. To spell words ending sure/ ture**	**L.I.- To spell words with ask/ ast/ ass spelling pattern.**
untidy	measure	ask
unhappy	treasure	mask
undone	leisure	flask
unkind	displeasure	fast
unnecessary	future	last
enlarge	mixture	vast
enclose	nature	blast
enable	picture	master
incorrect	puncture	disaster
inaccurate	texture	class
imperfect	fracture	glass
impossible	adventure	grass

Reading
L.I.- To answer literal questions.
L.I.- To create questions.

- Go to this website https://www.getepic.com/students
- Enter this class code- **ghx1097**
- Choose your name

- Read 'B is for Bagpipes- A Scotland Alphabet' **page 55-76 (S to Z)**
- Answer the following questions in either your home learning jotter or on Notes/Pages on your iPad/Chrome book and upload your completed work onto Sessaw.
- Remember to answer in sentences, with a capital letter and full stop.
- Scan your reading to find key words from the questions.
- Use the words in the question to help construct your answer.

'B is for Bagpipes'

1) What is the name given to the curved stick used to play shinty?
2) Which native plant would weavers use to make blue dye to colour sheep's wool?
3) What year was the English and Scottish parliaments joined by the Treaty of Union?
4) What are Scottish wildcats sometimes called?
5) When was the Battle of Stirling bridge?

Can you create 3 questions from your reading for the letters X for Saint Andrew's Cross, Y for Yule and Z for Zetland.

Numeracy
Starter
MATHEMATICS | NUMBER CHALLENGE #3

NUMBER CHALLENGE

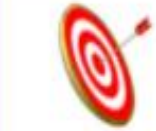

My time target is:

Time to complete

My goals for next time are...

BRONZE	SILVER	GOLD
20	9	56
Half of it	X 7	Divide by 7
Plus 2	Subtract 3	X by itself
Divide by 3	¼ of this	+ 16
X by 6	⅔ of this	15% of this
+ 1	X by 4	Multiply by 9
Double it	Plus 2	Half of this
- 1	Divide by 7	Divide by 6
Divide by 7	Plus 9	½ of it
X by 3	Double it	1/5 of it
=	=	=

Maths- Perimeter- Teaching video posted on Seesaw with follow up differentiated tasks.

L.I. To calculate the perimeter (distance around the outside) of regular and irregular shapes.

Examples

Find the perimeter of each of these shapes:

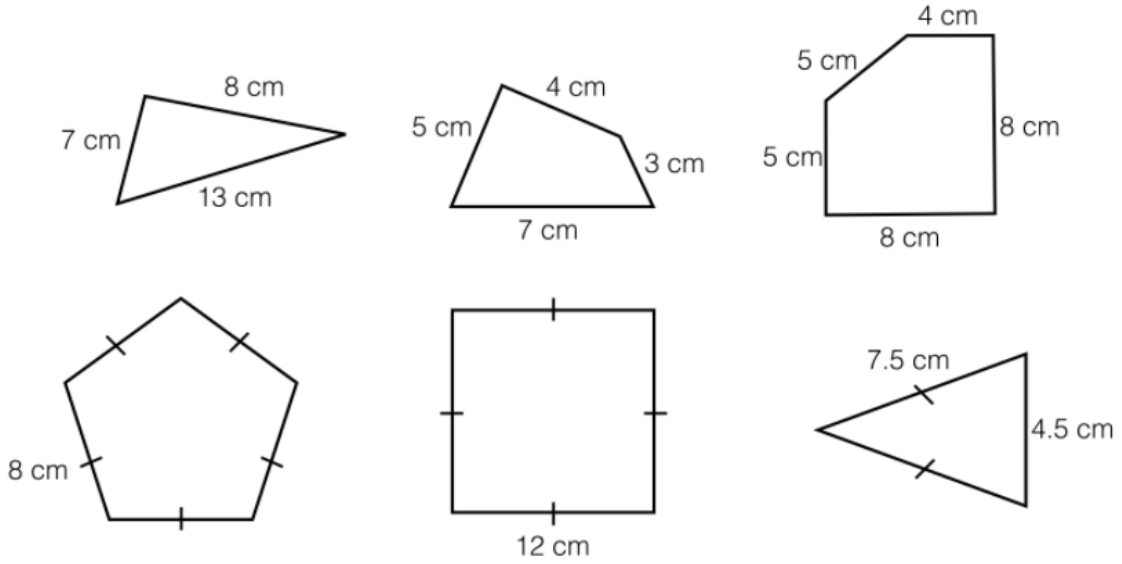

Pierre finds the perimeter of this rectangle as follows:

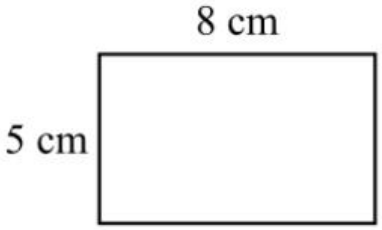

Perimeter = 5 + 8 = 13 cm

Explain why Pierre is wrong.